पुणा International School
Shree Swaminarayan Gurukul, Zundal

SUMMATIVE ASSIGNMENT 2024-25	
Grade – Jr.KG	Subject- MATH

1. **Write number counting 1 -30**

1	11	21

2. **Write after numbers.**

2		6	
9		4	
1		8	
5		3	

3. **Write before and after numbers.**

	22			11	
	15			19	
	20			27	
	17			21	
	23			16	
	18			25	
	12			29	

4. Write the number names.

1	One		
2	Two		
3	Three		
4	Four		
5	Five		
6	Six		
7	Seven		
8	Eight		
9	Nine		
10	Ten		

5.

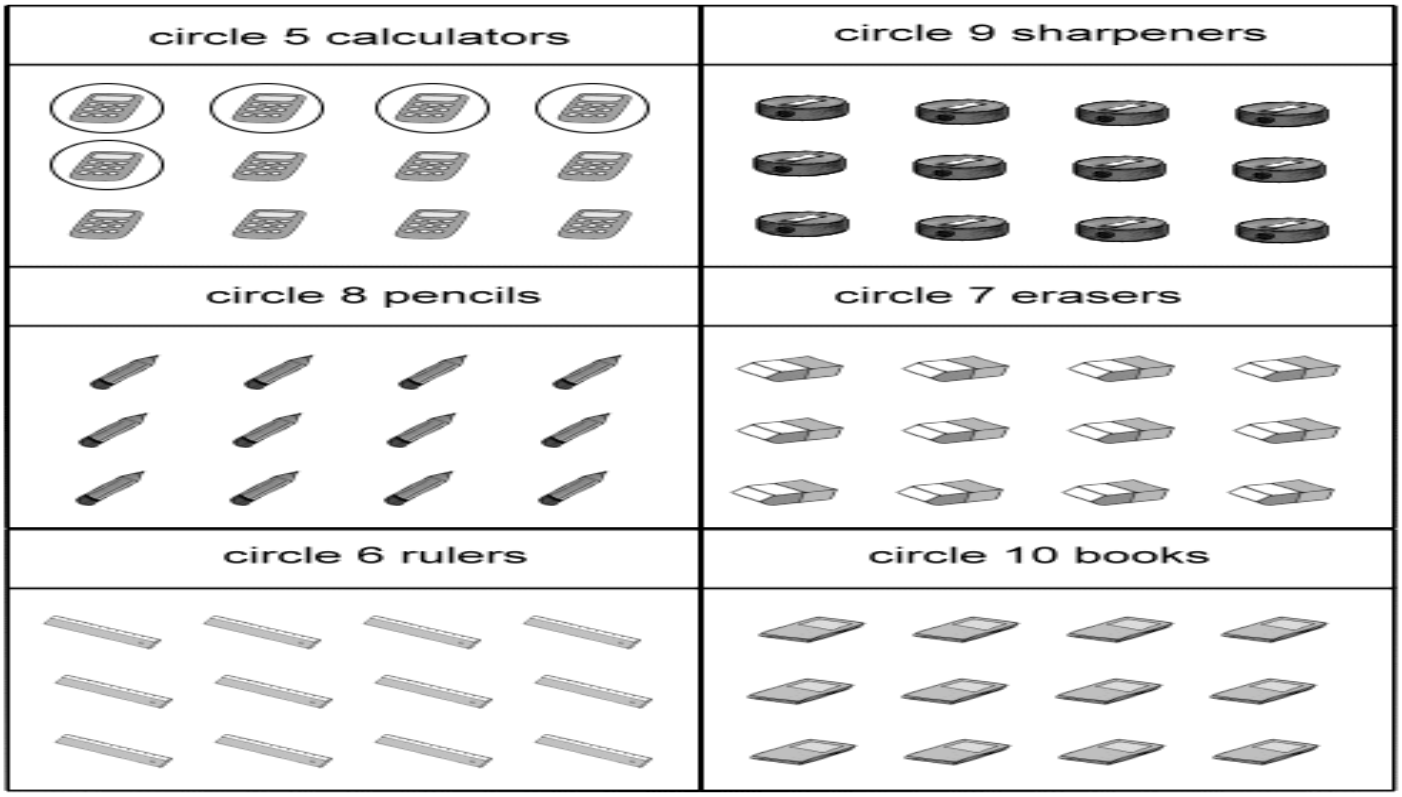

Circle the objects as per the given number

6.

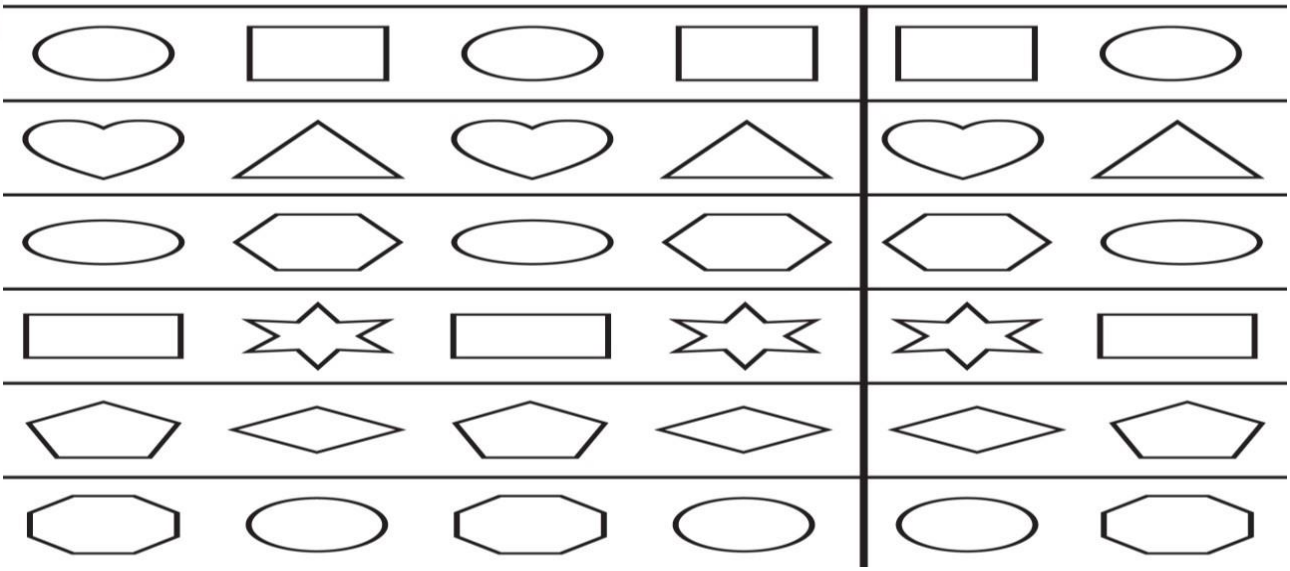

Continue the pattern.

7. **Write the missing numbers.**

1	11	21
		22
3		
	15	
		26
8		
		29
10		

8.

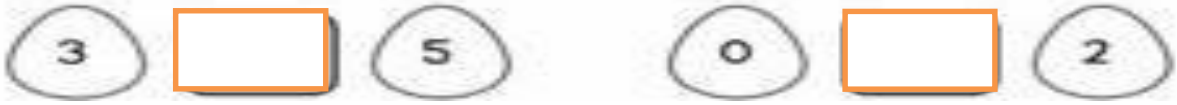

Write between numbers.

9.

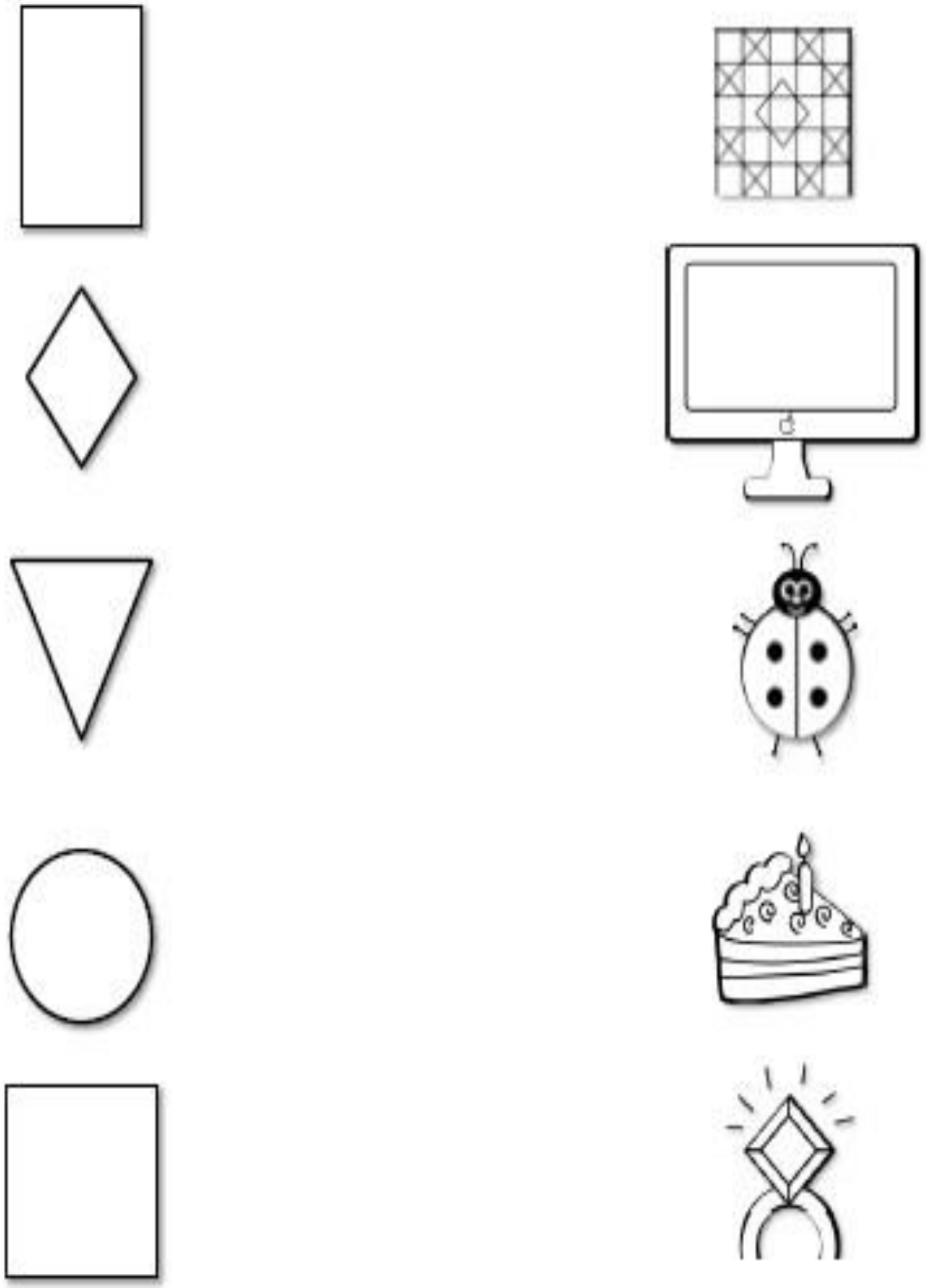

Match the shapes with the given object.

10.

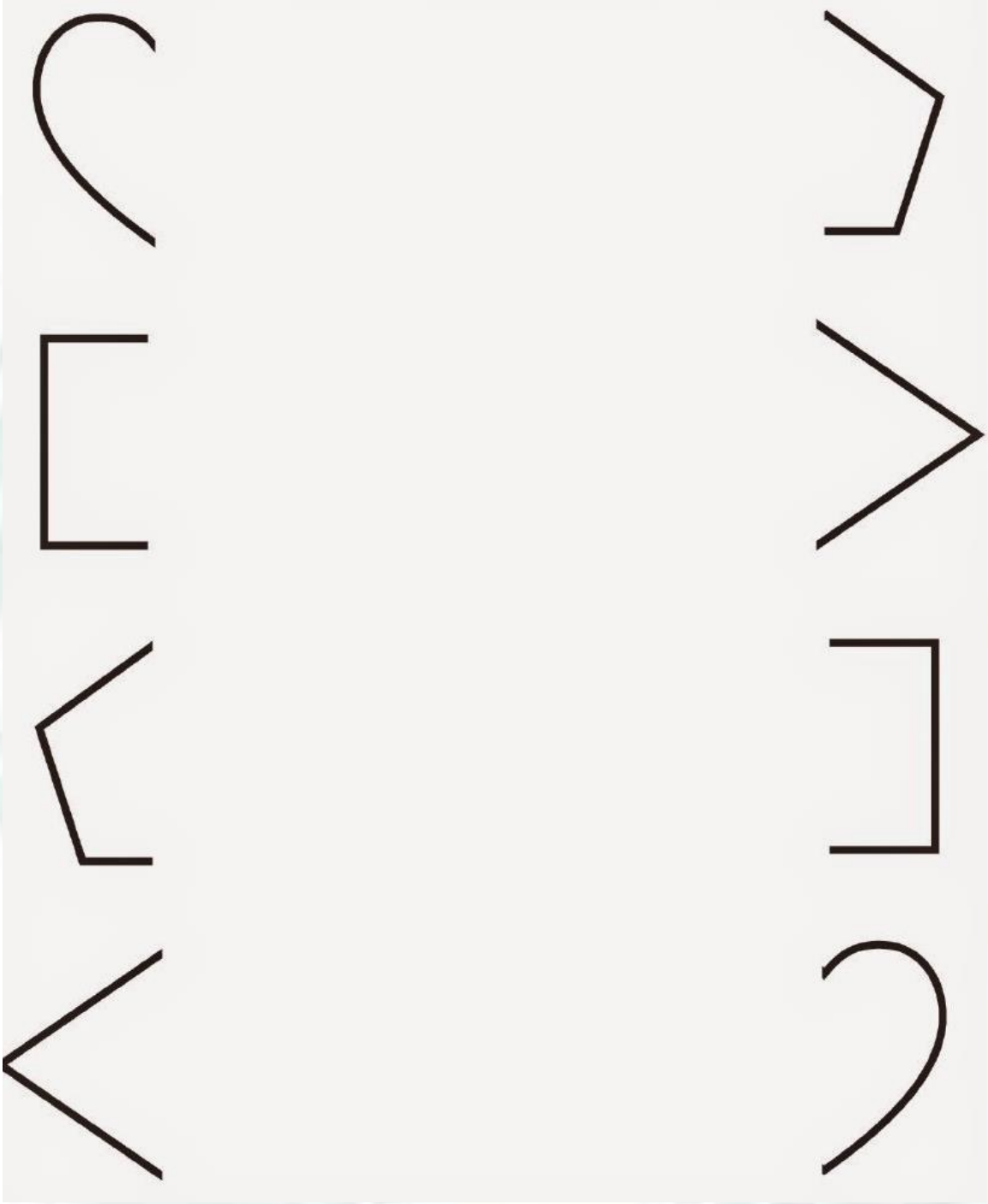

Draw a line to connect each shape with its other half.

11.

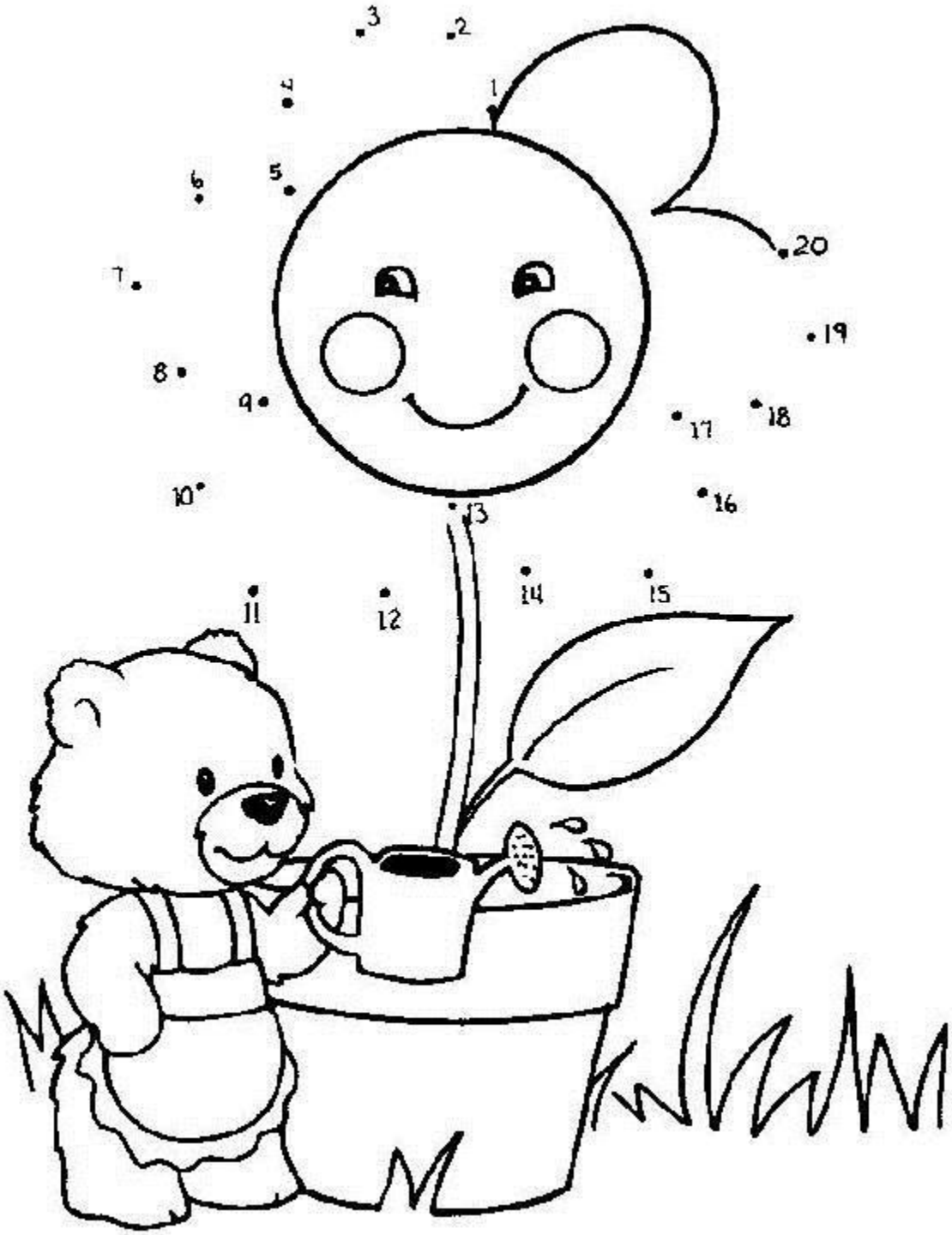

Join the dots and colour the picture.